Way Cool Algebra **Factor Puzzles** Name _____

Look at the 3 Factor Puzzles below. What is the relationship between the numbers within?

A)

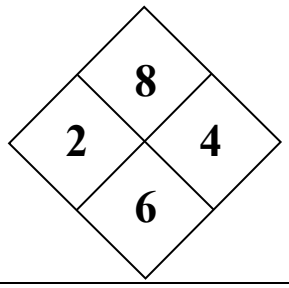

B)

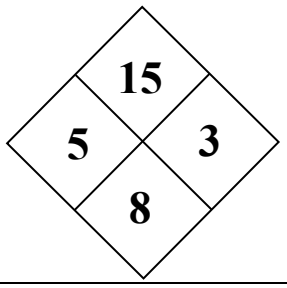

C)

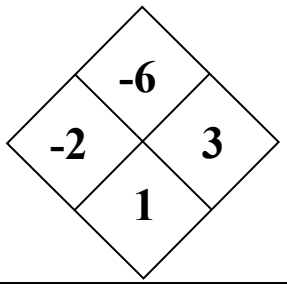

Use the **pattern** you discovered in the examples above to **figure** out each **Factor Puzzle**.

1)

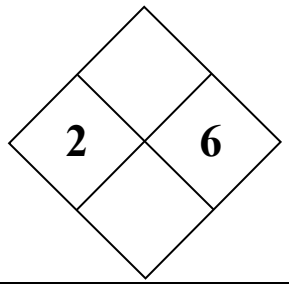

2)

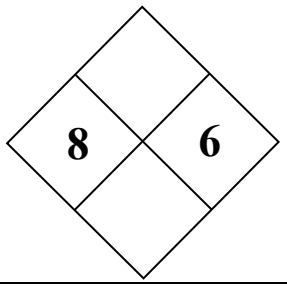

3)

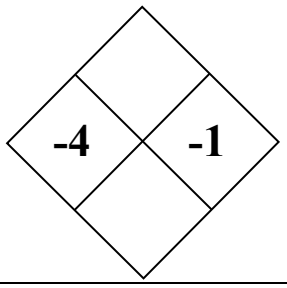

4)

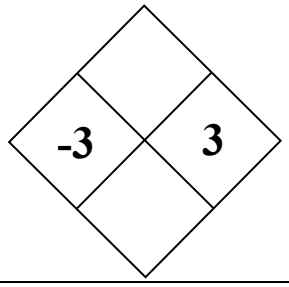

5)

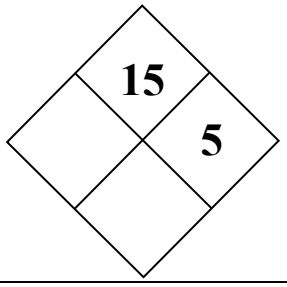

6)

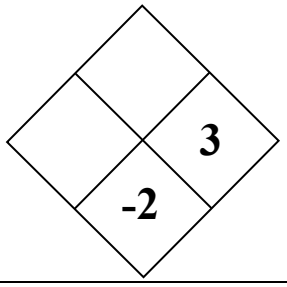

7)

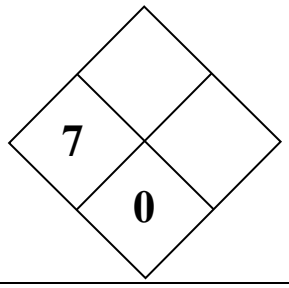

8)

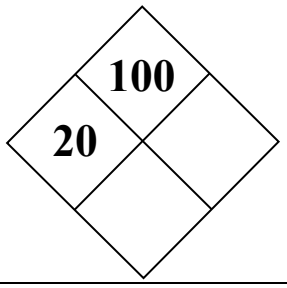

9)

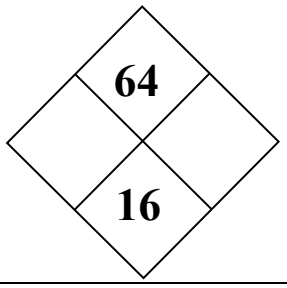

11)

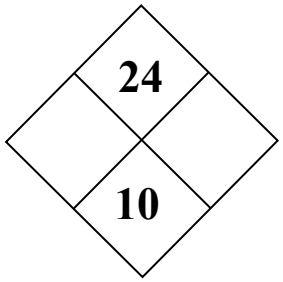

12)

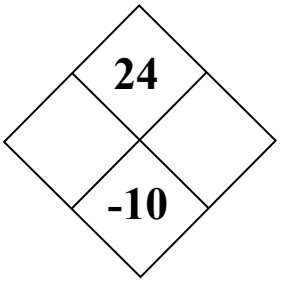

13)

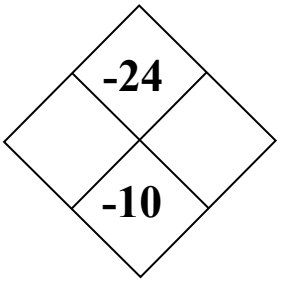

14)

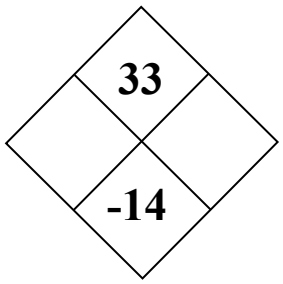

15)

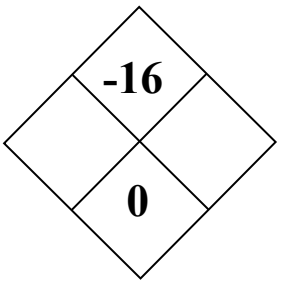

16)

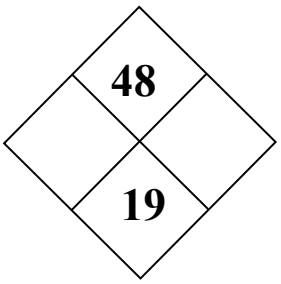

Copyright 2000 – 2025 © **Way Cool Algebra**